Lecture d'une Horloge Analogique (A)

Nom: _____ Date: _____

Lisez chaque heure et écrivez-la dans l'espace sous l'horloge.

1.
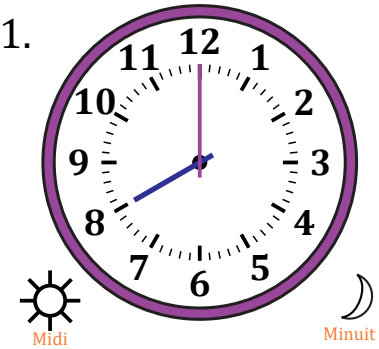

_____

2.
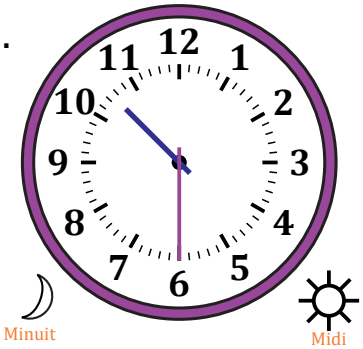

_____

3.
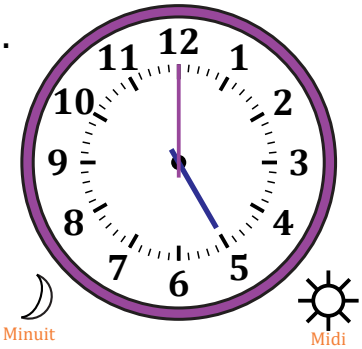

_____

4.
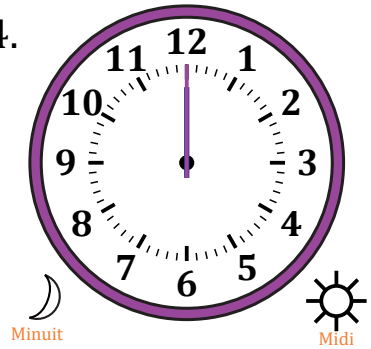

_____

5.
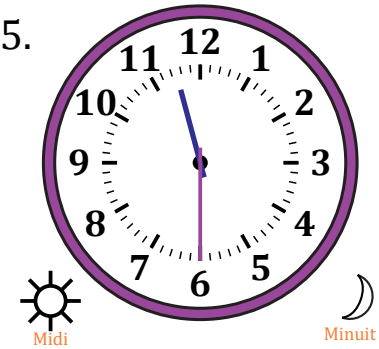

_____

6.
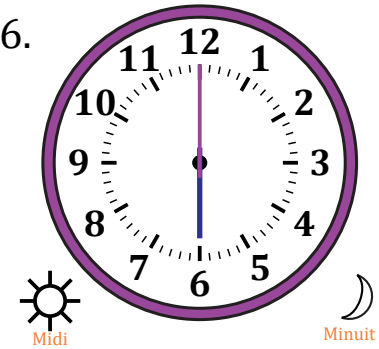

_____

7.
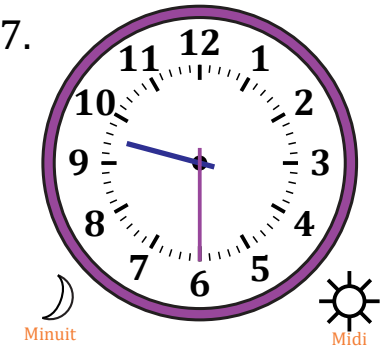

_____

8.
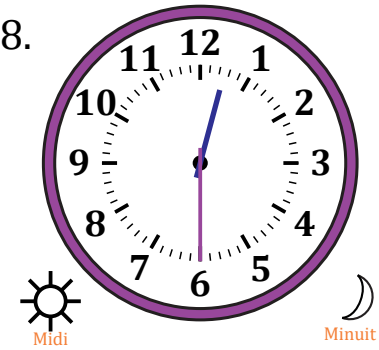

_____

9.
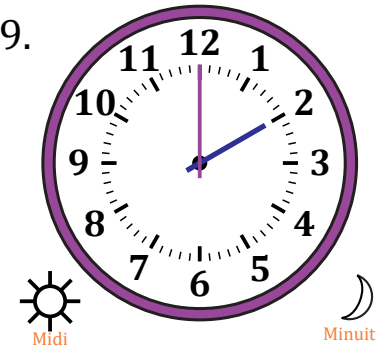

_____

10.
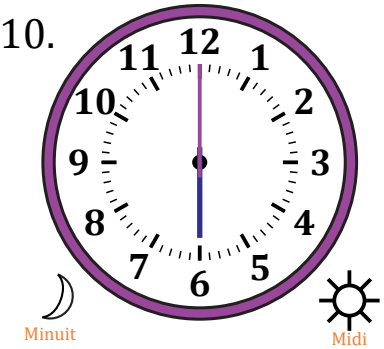

_____

11.
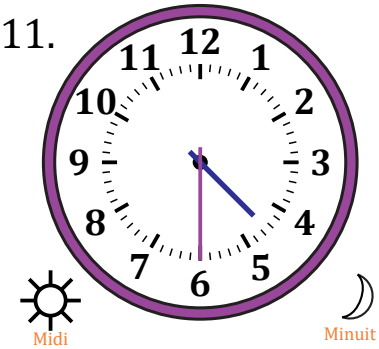

_____

12.
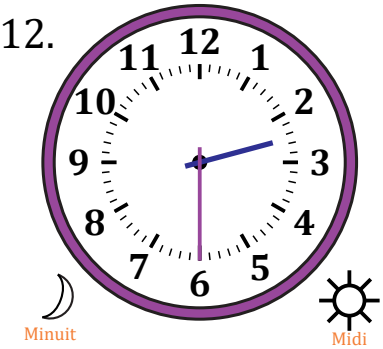

_____

Lecture d'une Horloge Analogique (A) Solutions

Nom: _____ Date: _____

Lisez chaque heure et écrivez-la dans l'espace sous l'horloge.

1. 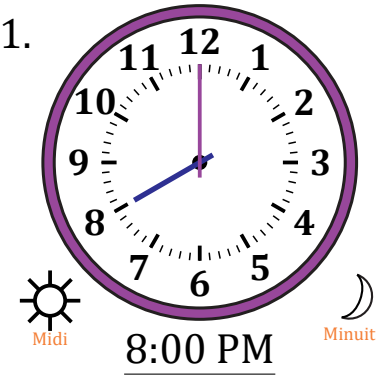

8:00 PM

2. 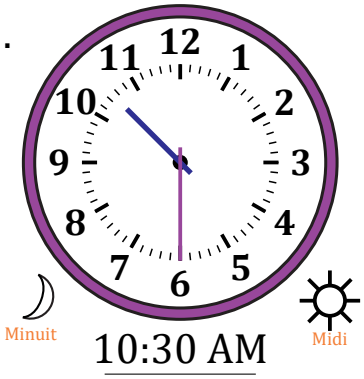

10:30 AM

3. 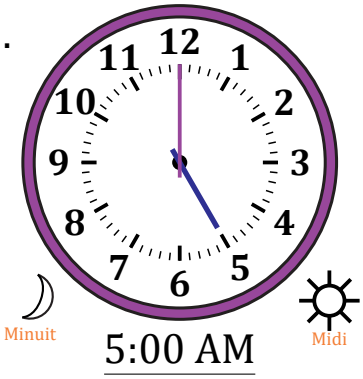

5:00 AM

4. 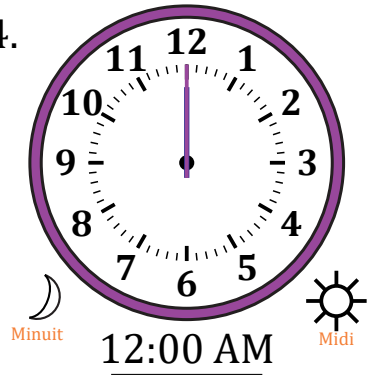

12:00 AM

5. 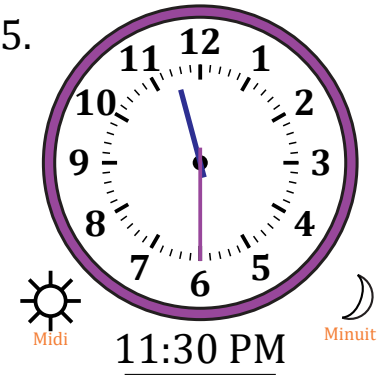

11:30 PM

6. 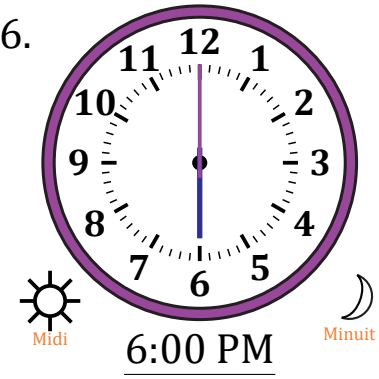

6:00 PM

7. 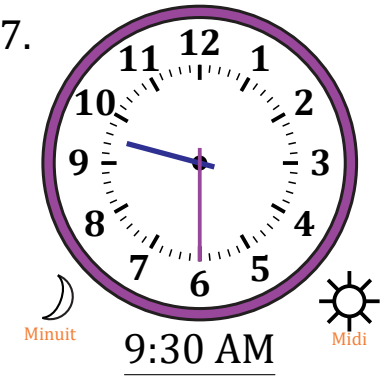

9:30 AM

8. 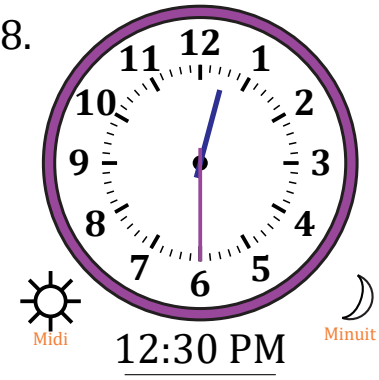

12:30 PM

9. 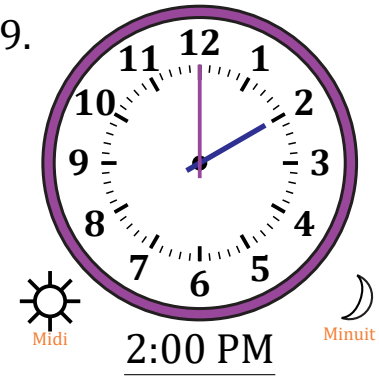

2:00 PM

10. 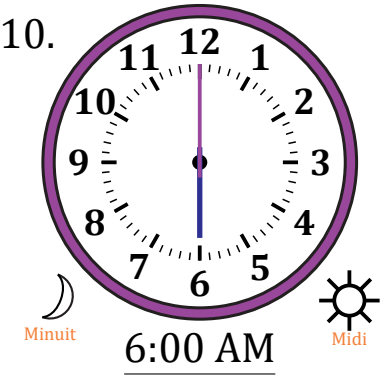

6:00 AM

11. 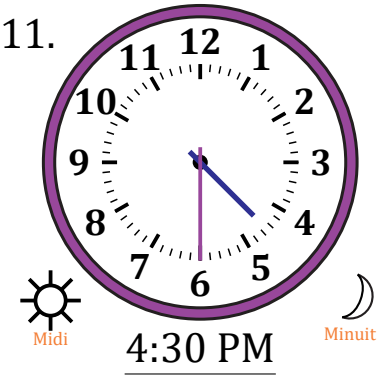

4:30 PM

12. 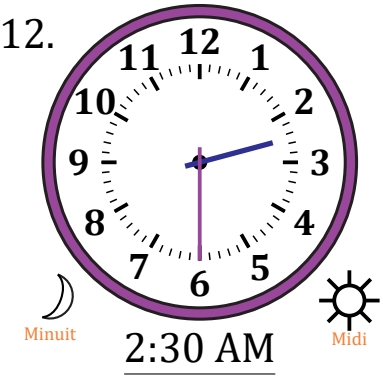

2:30 AM