Lecture d'une Horloge Analogique (C)

Nom: _____ Date: _____

Lisez chaque heure et écrivez-la dans l'espace sous l'horloge.

1.
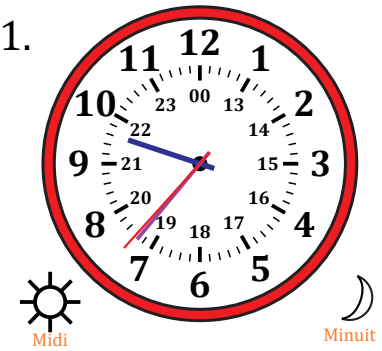

_____

2.
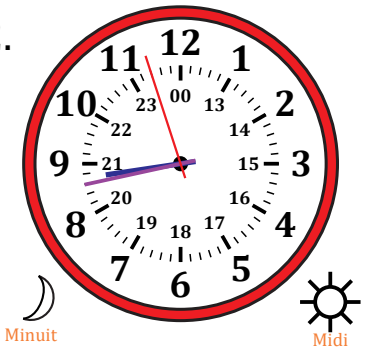

_____

3.
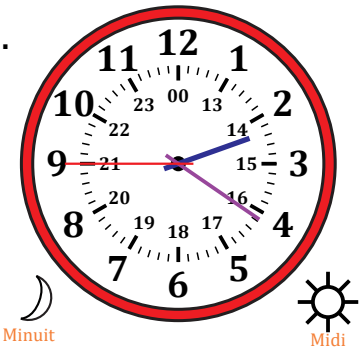

_____

4.
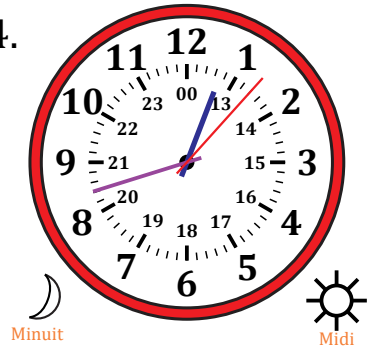

_____

5.
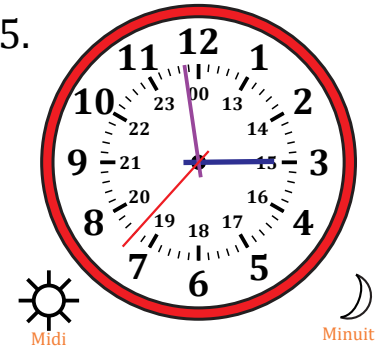

_____

6.
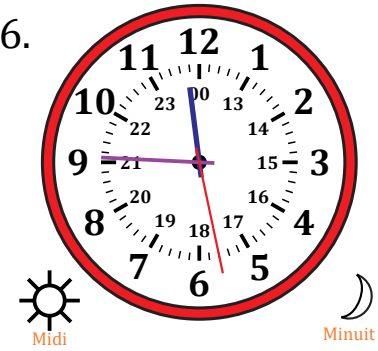

_____

7.
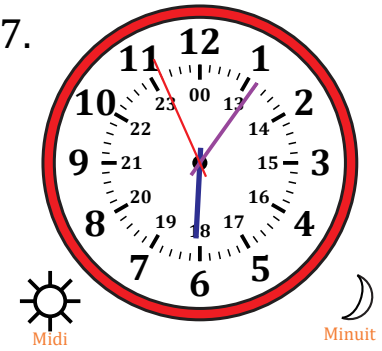

_____

8.
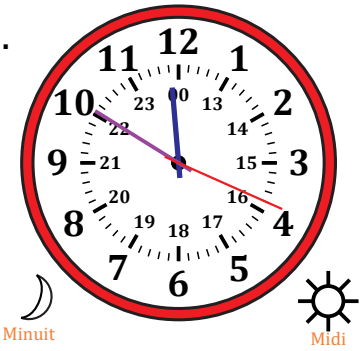

_____

9.
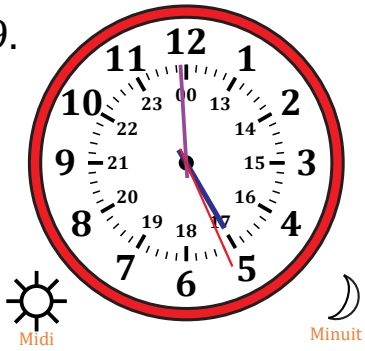

_____

10.
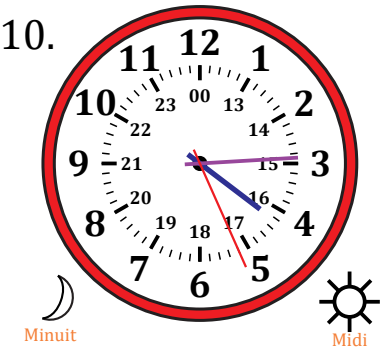

_____

11.
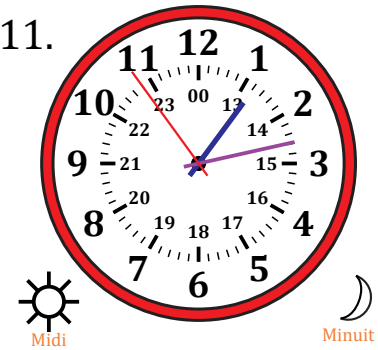

_____

12.
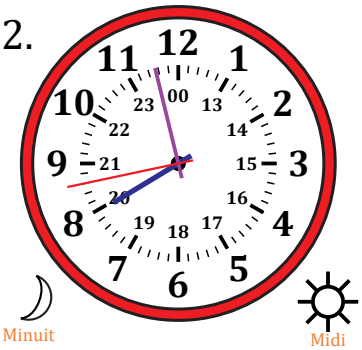

_____

Lecture d'une Horloge Analogique (C) Solutions

Nom: _____ Date: _____

Lisez chaque heure et écrivez-la dans l'espace sous l'horloge.

1. 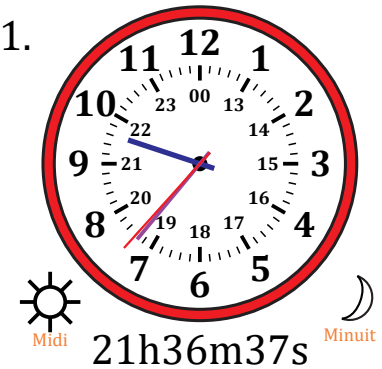

21h36m37s

2. 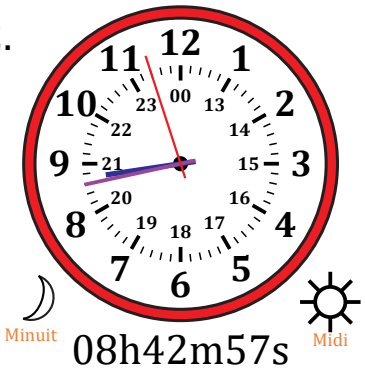

08h42m57s

3. 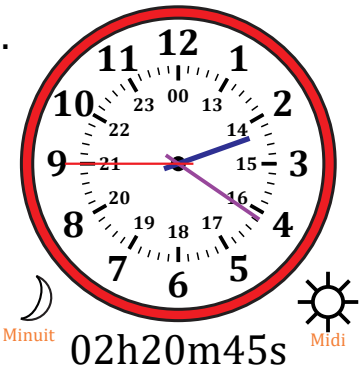

02h20m45s

4. 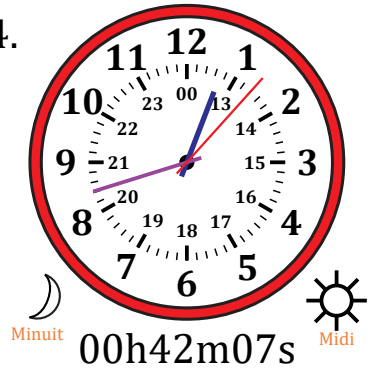

00h42m07s

5. 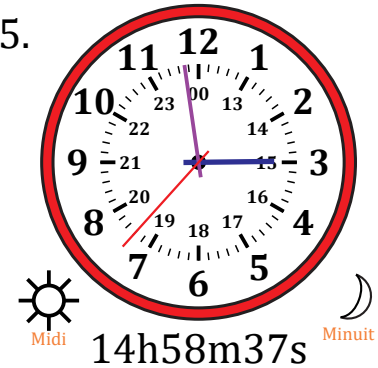

14h58m37s

6. 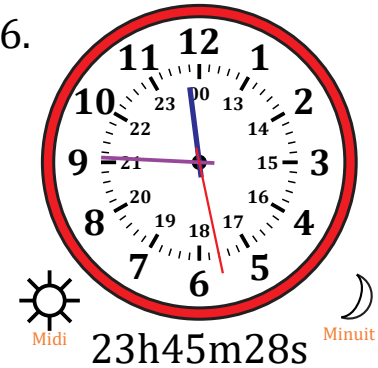

23h45m28s

7. 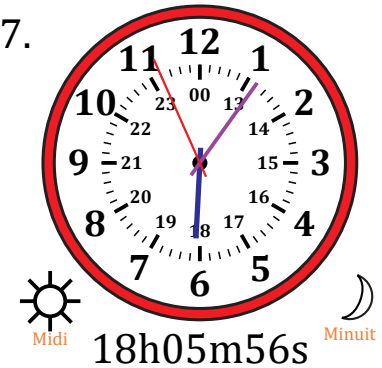

18h05m56s

8. 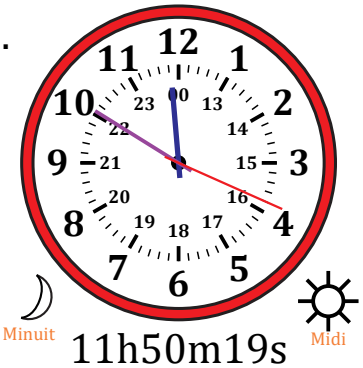

11h50m19s

9. 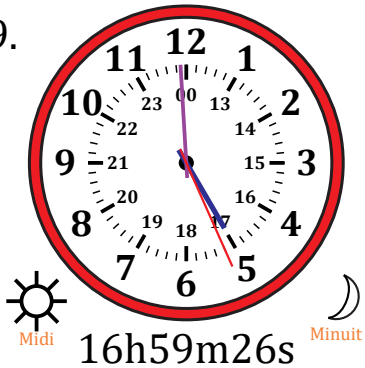

16h59m26s

10. 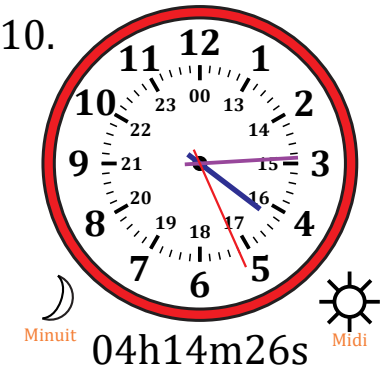

04h14m26s

11. 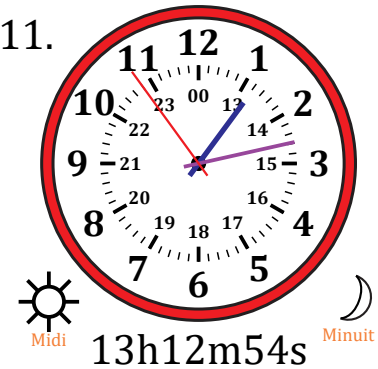

13h12m54s

12. 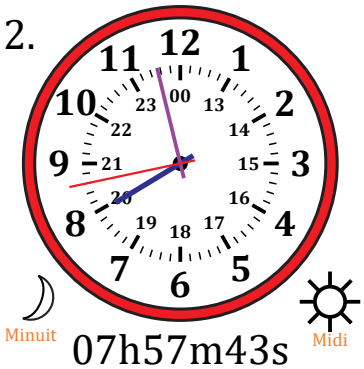

07h57m43s