Lecture d'une Horloge Analogique (A)

Nom: _____ Date: _____

Lisez chaque heure et écrivez-la dans l'espace sous l'horloge.

1.
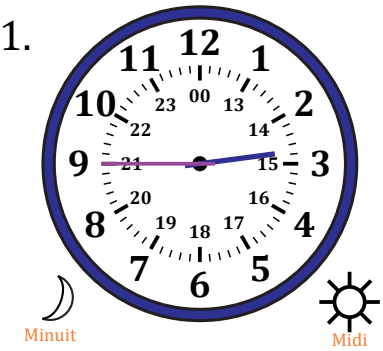

_____

2.
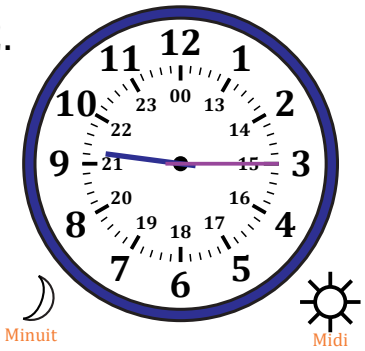

_____

3.
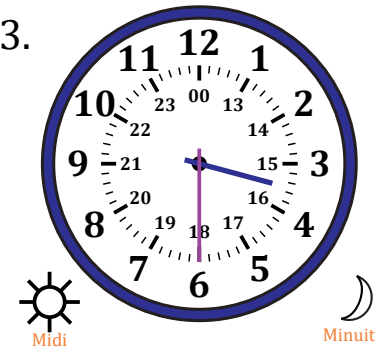

_____

4.
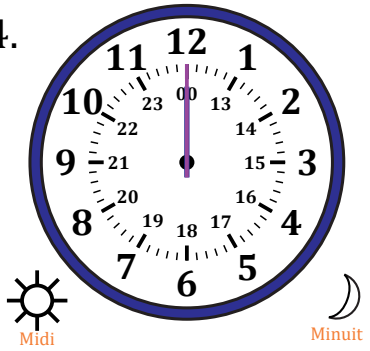

_____

5.
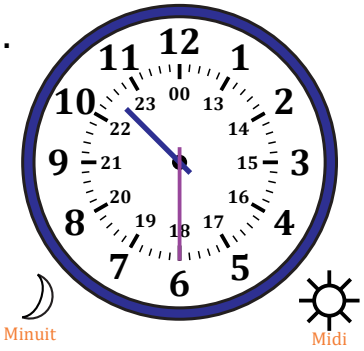

_____

6.
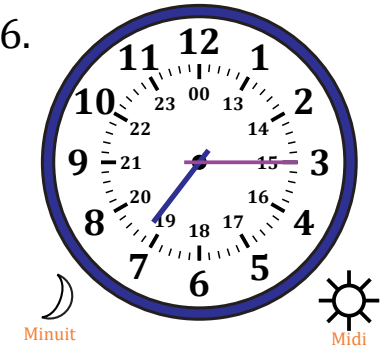

_____

7.
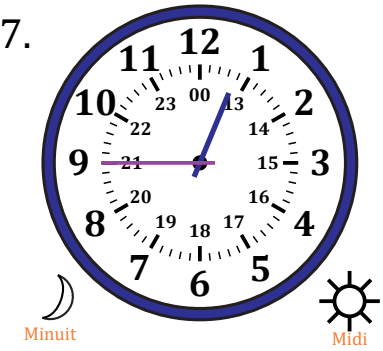

_____

8.
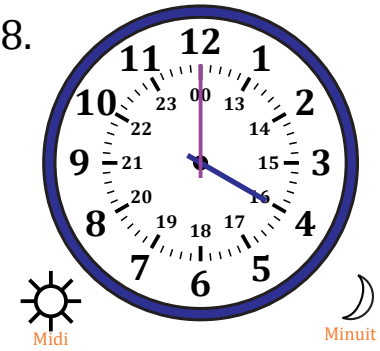

_____

9.
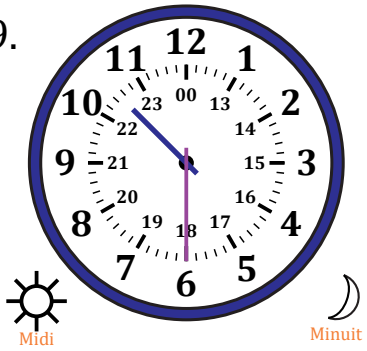

_____

10.
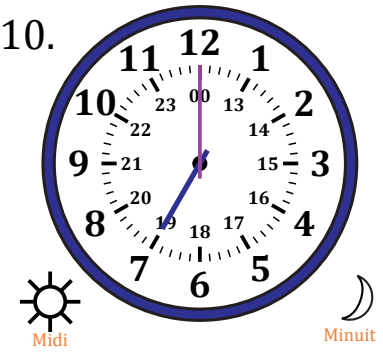

_____

11.
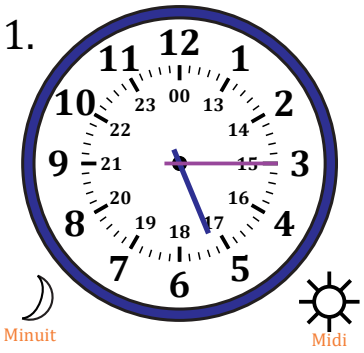

_____

12.
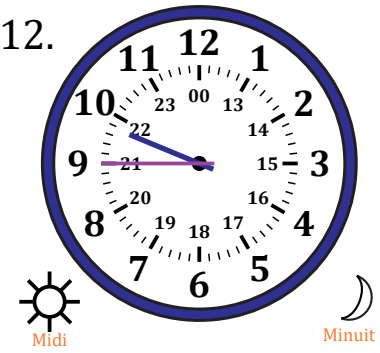

_____

Lecture d'une Horloge Analogique (A) Solutions

Nom: _____ Date: _____

Lisez chaque heure et écrivez-la dans l'espace sous l'horloge.

1. 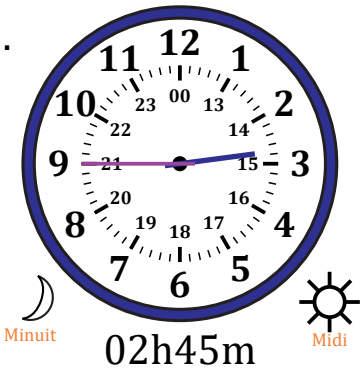

02h45m

2. 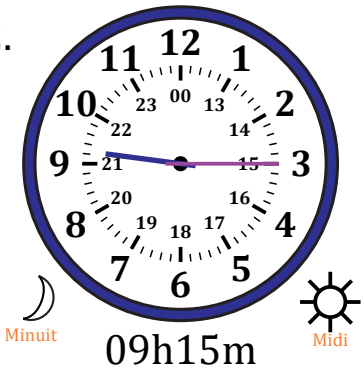

09h15m

3. 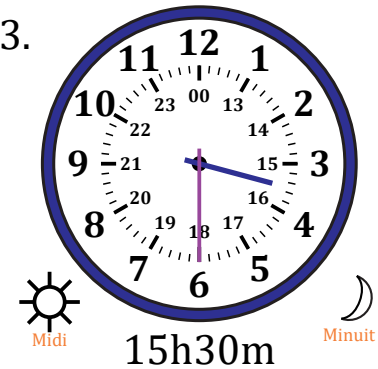

15h30m

4. 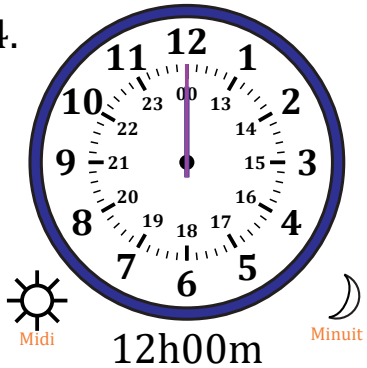

12h00m

5. 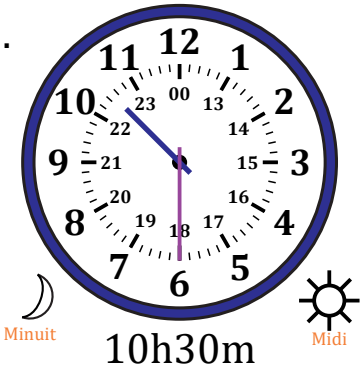

10h30m

6. 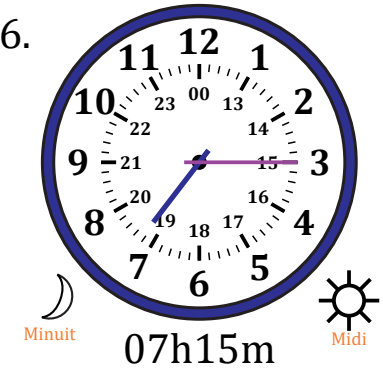

07h15m

7. 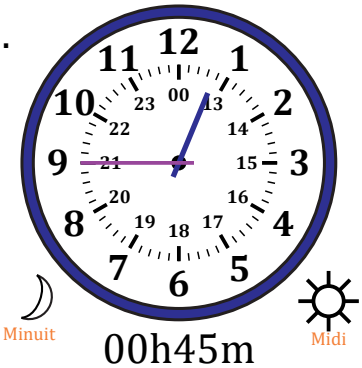

00h45m

8. 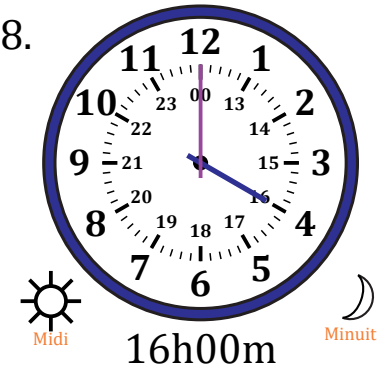

16h00m

9. 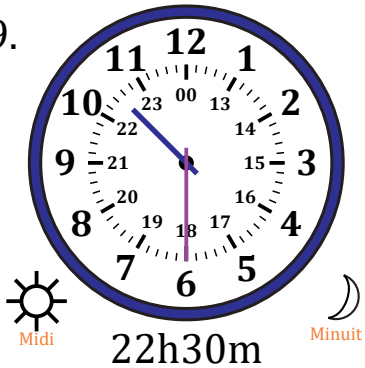

22h30m

10. 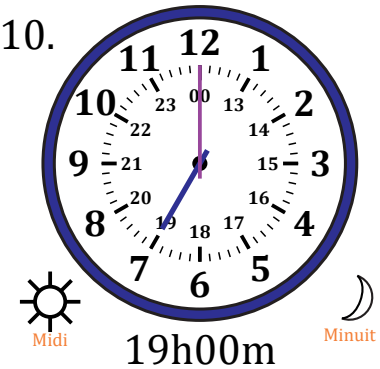

19h00m

11. 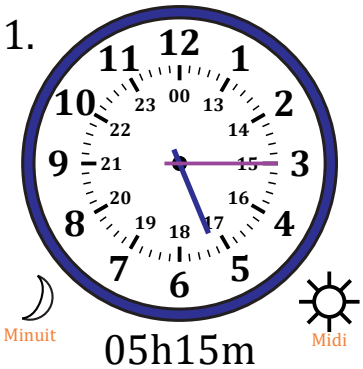

05h15m

12. 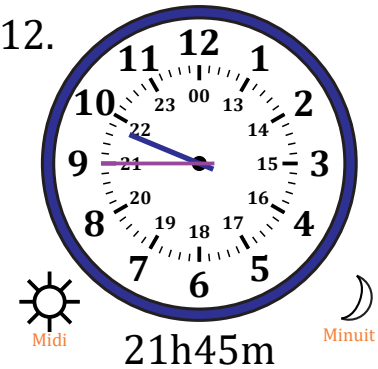

21h45m