Fractions Équivalentes (C)

Nom: _____ Date: _____

Colorez le deuxième modèle de la même façon que le premier ensuite déterminez les fractions équivalentes.

1. 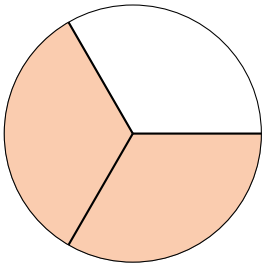 = 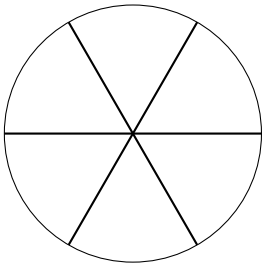 — = —

2. 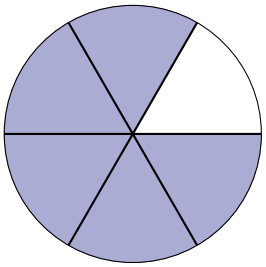 = 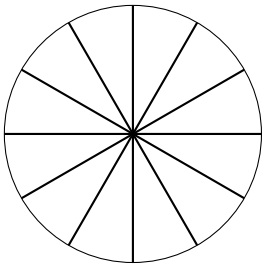 — = —

3. 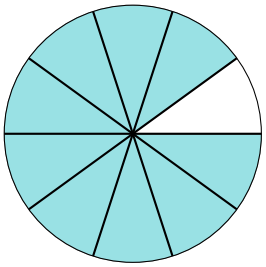 = 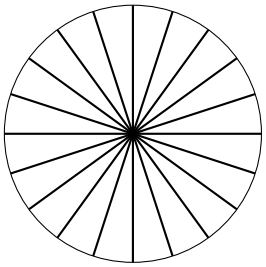 — = —

4. 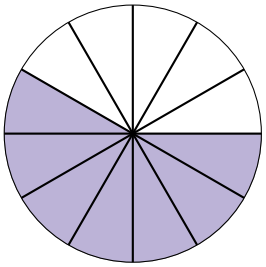 = 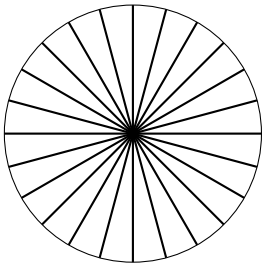 — = —

5. 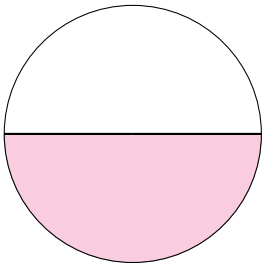 = 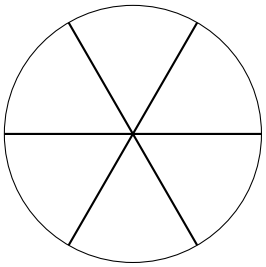 — = —