Coloriage des Fractions (H)

Colorez chaque groupe de figures pour représenter chaque fraction.

1.

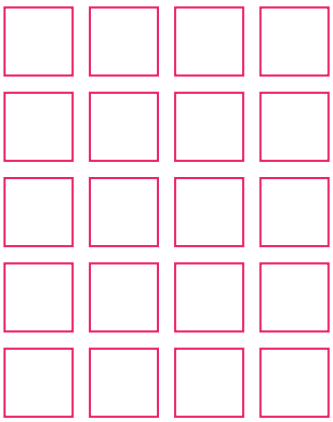

$\frac{1}{4}$

2.

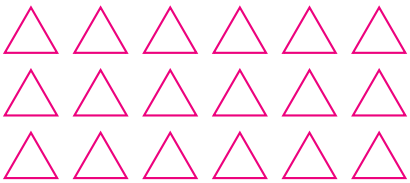

$\frac{1}{3}$

3.

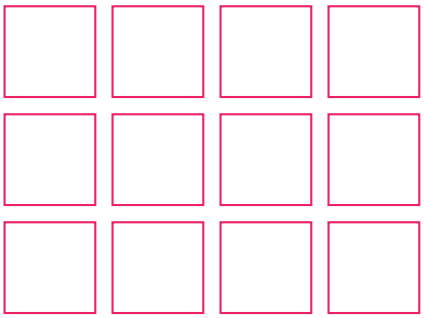

$\frac{2}{3}$

4.

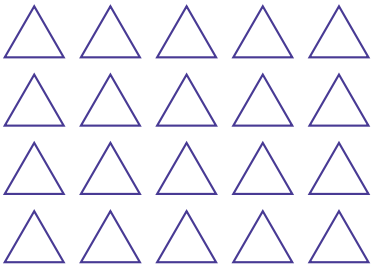

$\frac{3}{4}$

5.

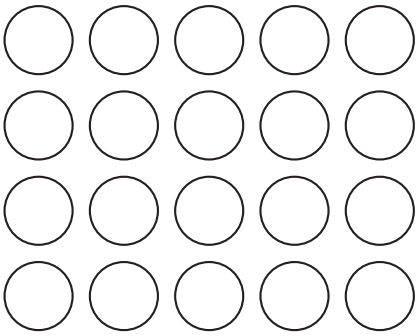

$\frac{1}{2}$

6.

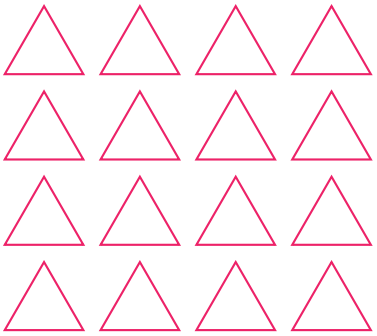

$\frac{3}{4}$

Coloriage des Fractions (H) Réponses

Colorez chaque groupe de figures pour représenter chaque fraction.

1.

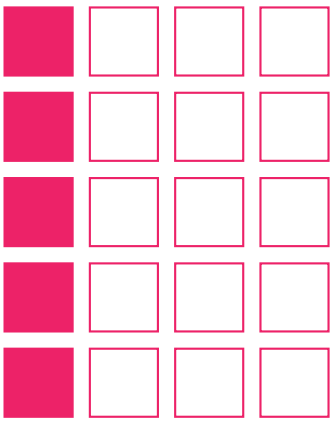

$\frac{1}{4}$

2.

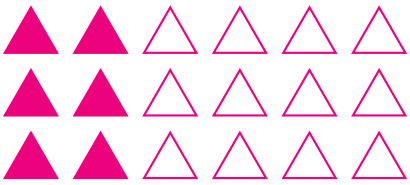

$\frac{1}{3}$

3.

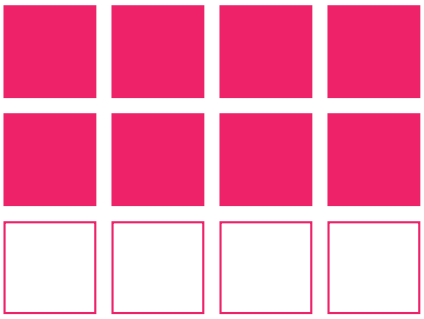

$\frac{2}{3}$

4.

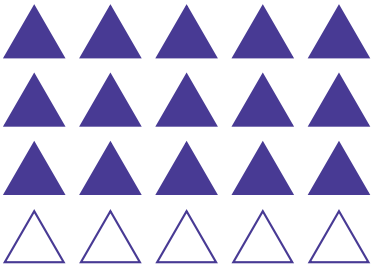

$\frac{3}{4}$

5.

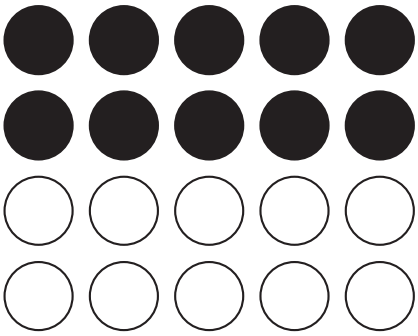

$\frac{1}{2}$

6.

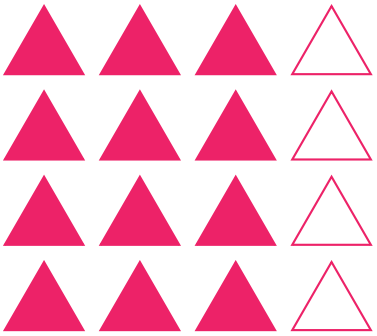

$\frac{3}{4}$